


第 5 单元

6~10的认识和加减法

第 8 课时 10 的认识




探究新知






摆10朵  。



拨一拨。









十位 个位

1

0

十位上1个珠子表示1个十



9



10

10



9



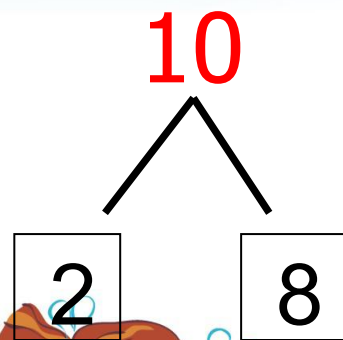
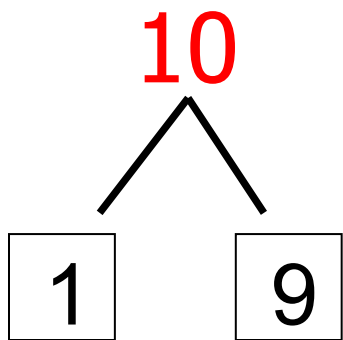
7

8

6

5

先用  摆一摆，再填数。



做一做。

哪两个数合起来是10？

