

人教版一年级上册第九单元

总 复 习

一年级
上册

位置 { 上下、前后
左、右


认识图形 (一) { 立体图形
图形的拼组

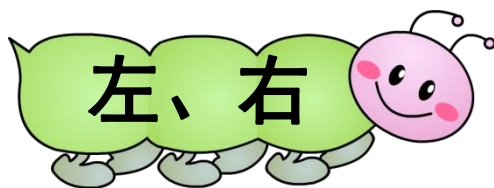
数与计算 { 1~5 的认识、加减法
6~10 的认识、加减法
11~20 的认识、加减法
20 以内进位加法 (凑十法)

认识钟表 { 认识钟面
认识整时

上下、前后


1.





这是右手。

2.



另一只手是左手






3.


7	8	9	10	11	12	13	14	15	16	17	18	19	20
---	---	---	----	----	----	----	----	----	----	----	----	----	----

4.



从左数起， 是第 18 个珠子。

把第 14 个珠子涂上红色。



5.

$3 + 9$

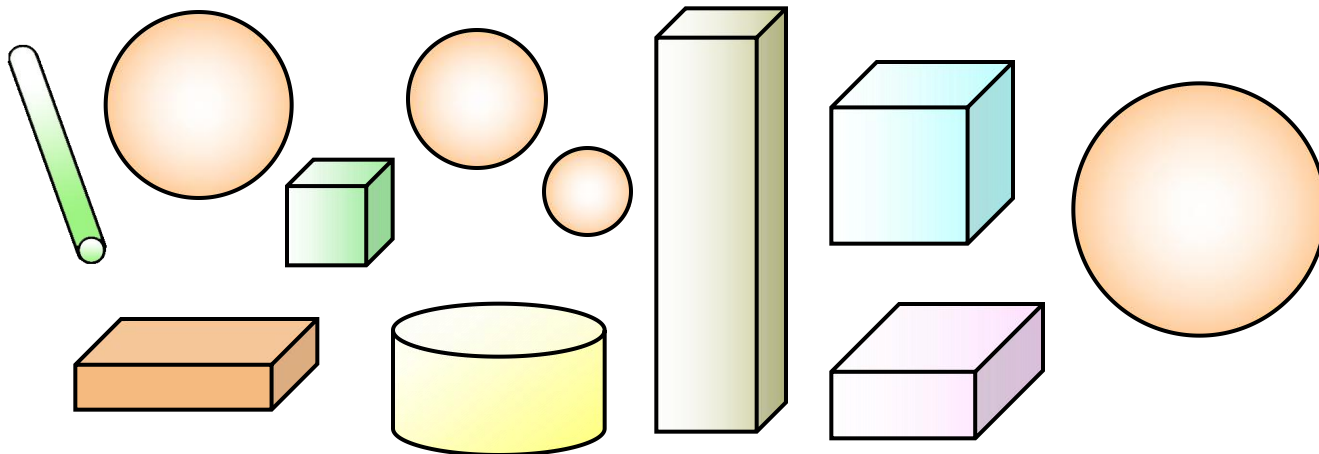
A cartoon boy with brown hair, wearing a blue sweater, is pointing towards the right. A speech bubble above him contains the equation $3 + 9$.

12

A cartoon girl with brown hair in a ponytail, wearing a pink sweater, is pointing towards the left. A speech bubble above her contains the number 12.

认识图形

6.



正方体 (2) 个

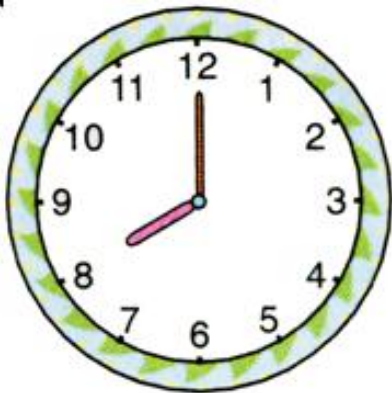
圆柱 (2) 个

长方体 (3) 个

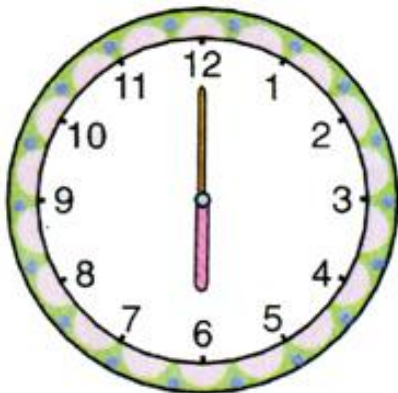
球 (4) 个

认识钟表

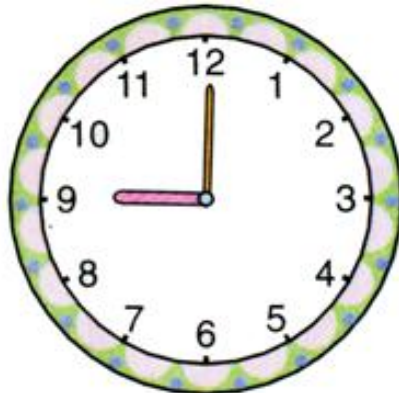
7.



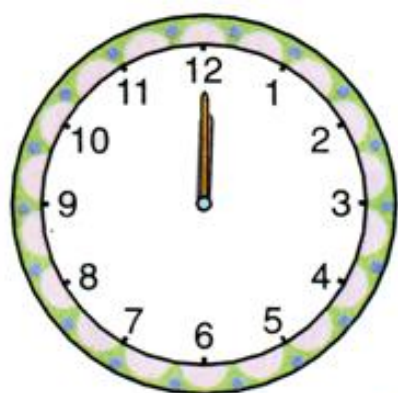
8 : 00



6 : 00



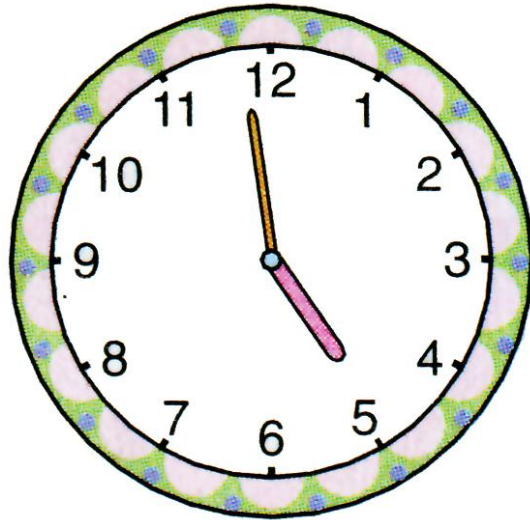
9 : 00



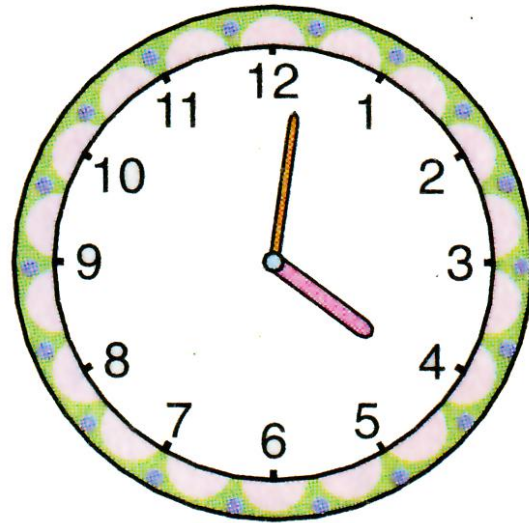
12 : 00

认识钟表

8.




快5时了



4时过一点儿

用数学

9.



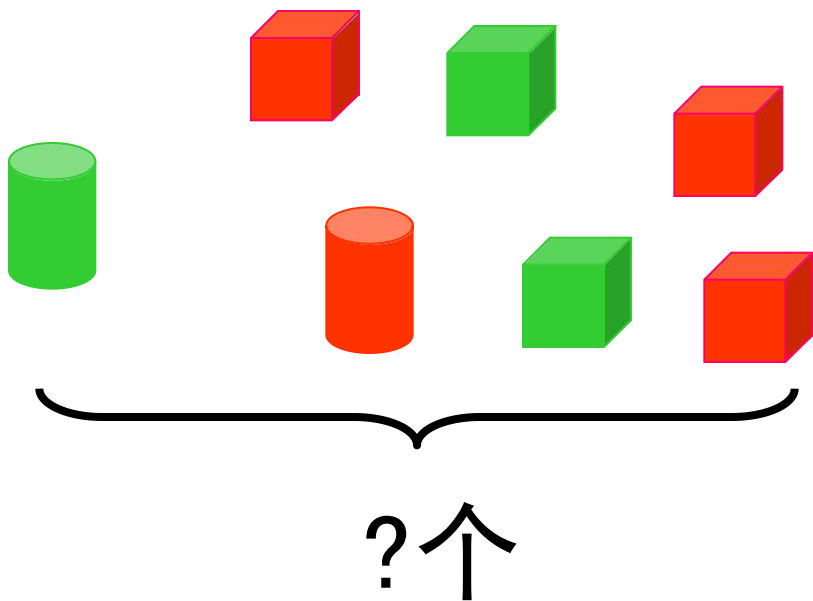
又开来 6 辆。



现在有几辆车？



$$\boxed{9} + \boxed{6} = \boxed{15} \text{ (辆)}$$



$$1+6=7$$

$$2+5=7$$

$$3+4=7$$